Cambridge Assessment International Education

Cambridge International AS & A Level

THINKING SKILLS **9694/31**

Paper 3 Problem Analysis and Solution **May/June 2021**

2 hours

You must answer on the enclosed answer booklet.

You will need: Answer booklet (enclosed)
Calculator

INSTRUCTIONS

- Answer **all** questions.
- Follow the instructions on the front cover of the answer booklet. If you need additional answer paper, ask the invigilator for a continuation booklet.
- You should use a calculator where appropriate.
- Show your working.
  Where a final answer is incorrect or missing, you may still be awarded marks for correct steps towards a solution.
  In most questions, full marks will be awarded for a correct answer without any working. In some questions, however, you will not be awarded full marks if working needed to support an answer is not shown.

INFORMATION

- The total mark for this paper is 50.
- The number of marks for each question or part question is shown in brackets [ ].

This document has **8** pages.

DC (CE/FC) 200299/2
© UCLES 2021

1 There is a long-distance cycle route between Princeville and Queda, of total length 1560 km.

Eric plans to cycle along the whole route, leaving Princeville on Monday 1 August. He will cycle 50 km per day on Mondays, Tuesdays, Wednesdays, Thursdays and Fridays, and 30 km on Saturdays. He will have a rest day every Sunday. (There are 31 days in August.)

(a) Show that, by the end of August, Eric will have cycled 1270 km. [1]

(b) On what date and day of the week will Eric arrive in Queda? [2]

Eric decides he will cycle 11 km further than planned each day, but still keep Sundays as rest days.

(c) Show that Eric will be able to complete the route during August. [2]

Ferino also plans to cycle along the whole route from Princeville to Queda, but he will follow a four-day pattern. He will cycle 60 km on the first day, 40 km on the second day and 80 km on the third day. Then on the fourth day he will rest. He will repeat this pattern every four days. He is able to start his cycling on any day in July or August. (There are 31 days in July.)

Ferino makes a plan that means that, by the end of the day on 9 August, he will have covered exactly 400 km since the beginning of that month.

(d) **(i)** How far will Ferino cycle on 9 August? [1]

(ii) How much further in total will Ferino have cycled by the end of 19 August?
(Assume that he will not be due to reach Queda until after this date.) [1]

Ferino finds out that there is a concert in Queda on 31 August and he decides to change his plan so that he will arrive in Queda **before** 31 August.

(e) What is the latest date on which Ferino could leave Princeville? [3]

2

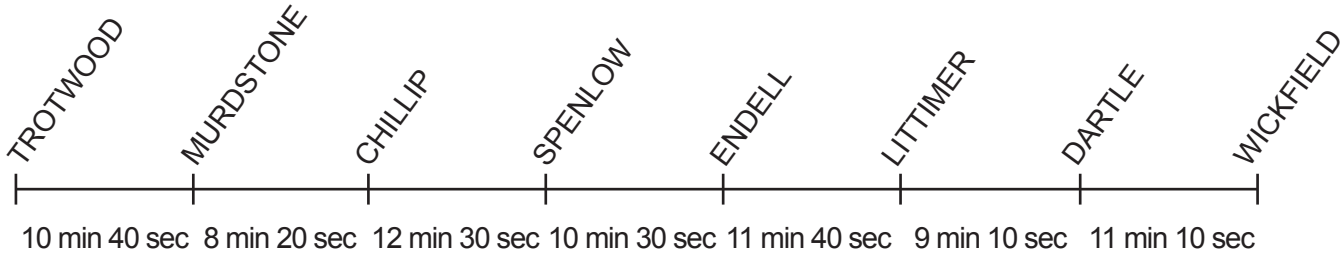

The Culean Coast Railway operates along the north coast of Culea, between Trotwood and Wickfield. Trains depart from both Trotwood and Wickfield at 15-minute intervals every day from 06:45 to 20:00 and then at 30-minute intervals until 22:30.

The diagram below shows the towns served by the railway and the travelling time between successive stations, e.g. 10 minutes 40 seconds between Trotwood and Murdstone. The control of the speed of the trains is such that these times are strictly observed.

At the intermediate stations, the length of time that a train is stationary depends on the number of passengers leaving and boarding the train. However, it is never less than 20 seconds and never more than 50 seconds.

(a) How many departures are there from Trotwood (and therefore also from Wickfield) every day? [1]

(b) What is the latest time at night that a train might arrive at Wickfield? [3]

(c) What is the smallest possible time interval between two trains arriving at Trotwood? [2]

The railway is cashless. All fares are charged by the use of smart cards, which passengers present to a card reader upon boarding and leaving a train. The cost of each journey is 40¢, which is deducted from the credit on the smart card upon boarding, plus 2¢ for every 10 seconds of travelling time between stations, which is deducted upon leaving.

(d) What is the cost of a journey from Spenlow to Murdstone? [2]

Passengers can top up the credit on their smart cards at any of the stations or online. When a card is topped up by $30 or more in a single payment, a bonus credit of 20% of the top up amount is also added to the card.

Martha lives in Endell and works in Littimer. She travels to and from work by train, but never uses her smart card at any other time.

She realises that she only has $2.20 credit left on her card and she will top up with a payment of $50 at Endell station this morning.

(e) Including today, how many days' travel will she have enough credit for when she has topped up her card this morning? [3]

When Daniel goes by train to visit his mother, the cost in either direction is $5.56.

(f) Between which two stations does Daniel travel when he visits his mother? [4]

3 John is looking for a hotel near a conference hall.

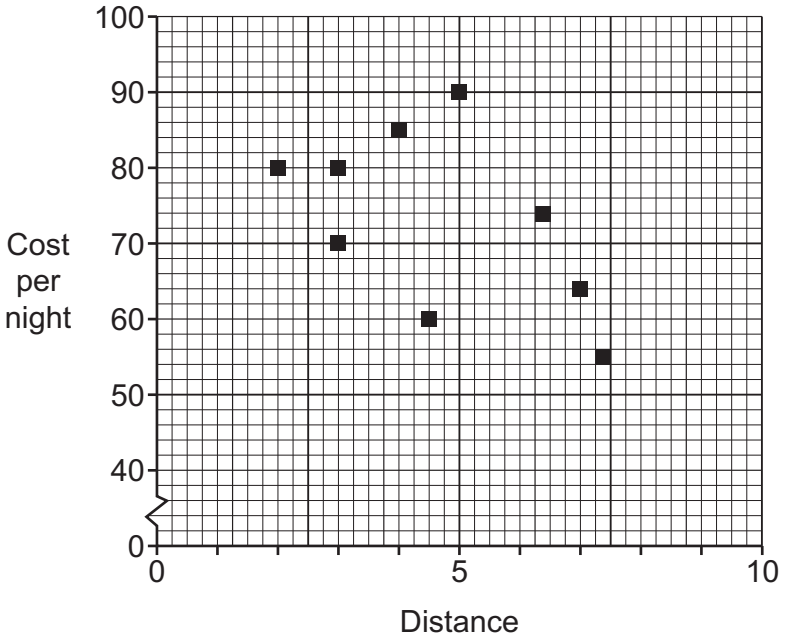

This is a list of the hotels available online, and a graph of the cost in $ against distance from the conference hall in km:

Hotel	*Distance*	*Cost per night*
Bessy	6.3	$74
Liza	4.5	$60
Liz	3.0	$80
Elsie	4.0	$85
Beth	7.0	$64
Elizabeth	3.0	$70
Betty	5.0	$90
Lisbet	2.0	$80
Libby	7.3	$55

John is not interested in any hotel if there is some hotel both at least as cheap and at least as close. (If two are the same, either would do.)

(a) **(i)** Which four hotels will he consider? [2]

(ii) Give **two** examples of a price and distance for a new hotel that would remove **just one** of these four from consideration. Each example must remove a different hotel, and identify it. [3]

Another hotel, the Eliza Lodge, does not have its details available online. It is 2.7 km away and costs $57 per night.

(b) Which hotels would be omitted from consideration if the Eliza Lodge had details online? [1]

Unfortunately, the Eliza Lodge does not have any rooms available.

John will need a taxi from the conference hall to the hotel in the evening and back again in the morning; this will increase the cost of his stay at any hotel. The price of a taxi involves a fixed charge and a cost related to the distance.

(c) **(i)** What is the lowest taxi rate per km that would result in just one of the hotels listed online being of interest? [3]

(ii) Which of the hotels listed online would cost the same total for taxi and accommodation at this rate, but not be chosen because it is further away? [1]

[Question 4 begins on the next page]

4

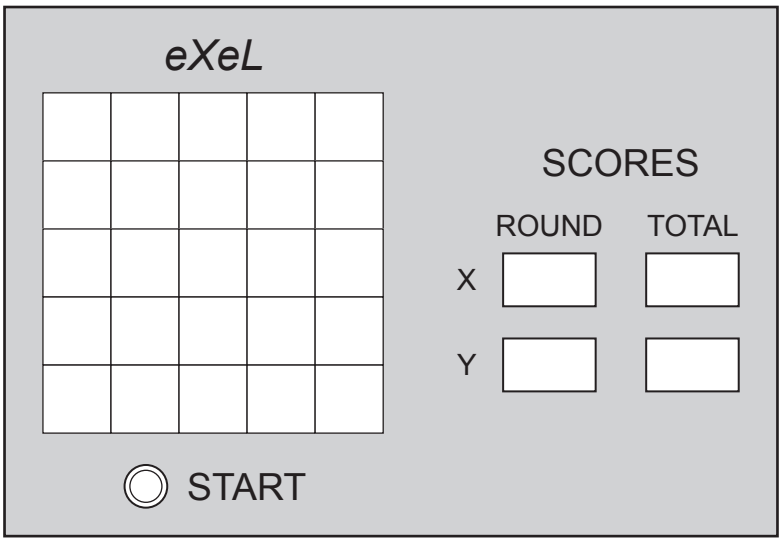

eXeL is a game for two players, played over at least two rounds on the electronic device shown below.

The 5 × 5 grid is on a touch screen. The individual squares of the grid can be identified as follows:

Aa	Ab	Ac	Ad	Ae
Ba	Bb	Bc	Bd	Be
Ca	Cb	Cc	Cd	Ce
Da	Db	Dc	Dd	De
Ea	Eb	Ec	Ed	Ee

To begin a new game, the START button must be pressed. This causes X and Y to appear in square Cc and the numbers 1, 2, 3, 4, 5, 6, 7 and 8 to appear three times each in the rest of the grid. For example, the grid might appear as follows:

4	3	8	7	6
6	2	4	5	7
8	5	X Y	1	3
5	1	7	2	8
1	6	2	3	4

The device is programmed so the same number never appears more than once in the same row or column. Otherwise, the numbers are positioned randomly.

While a game is in progress, the grid will automatically reset after each round has been completed, with another random arrangement of the numbers.

Before the game begins, the players decide who will be X and who will be Y, and also who will play first; in subsequent rounds the player taking the first turn alternates. They take turns to move their letter three squares along the touch screen each time. A player can choose to move three squares in one direction horizontally or vertically, or begin moving horizontally or vertically and make one 90° change of direction.

The number in the square that a player finishes their turn on disappears from the grid, and that number is added to the player's *round score* and also to his or her *total score*.

If, for example, playing on the grid shown above, X moves to Ba on her first turn and to Ac on her second turn while Y moves to De on his first turn and to Ae on his second turn, both players will have scored 14 so far and the grid will appear as follows:

4	3	**X**	7	**Y**
	2	4	5	7
8	5		1	3
5	1	7	2	
1	6	2	3	4

Players may move through empty squares, but must always finish a turn on a square containing a number, and must play if it is possible to do so. If one player cannot move their letter, the other player continues alone.

A round finishes as soon as one of the following occurs:

- One of the players has a *round score* of exactly 40. If this happens, a bonus of 20 is added to the player's *total score*.
- One of the players has a *round score* of greater than 40. If this happens, that player's *round score* becomes 0 and his or her *total score* reverts to its value at the end of the previous round.
- Neither player can move their letter.
- One of the players wins the game.

The game is won by the first player whose *total score* reaches or exceeds 120, provided that it does not cause that player's *round score* for the round in progress to be greater than 40.

(a) **(i)** What is the fewest number of turns that can possibly be needed for a player to achieve a *round score* of exactly 40? (This figure is not possible for all grids.) [1]

(ii) If a player does achieve exactly 40, what is the minimum *round score* for the other player, assuming they have been able to move their letter each turn? [2]

(b) Draw a grid that would give a player the choice of all eight different numbers to finish the first turn of the game on. [2]

[Question 4 continues on the next page]

(c) This is the appearance of a grid after Max and Katy have both had three turns during a round of *eXeL*.

8	1	6	3	4
7		**Y**	8	
3	2		1	
X	3	5	2	7
2	4	1		8

Max is X and Katy is Y. Katy's *round score* so far is 16.

(i) What is Max's *round score* so far? [2]

(ii) What number was in square Bc, where Katy's Y is at present? [1]

(iii) Give the scores for each of Katy's first two turns, identifying the square she moved to in both cases. [2]

(iv) How many possibilities are there for the appearance of the grid after they have both had their next turn? [2]

This is the current situation in a round of *eXeL* between Trixie and Lydia. Trixie is X and Lydia is Y. The *round scores* so far are Trixie 32, Lydia 26, and the *total scores* are Trixie 115, Lydia 103.

	8	**Y**		7
1	**X**		2	
	6		1	
	7			8
3	1	4		2

It is Lydia's turn to play.

(d) Show how Lydia can make sure she wins the game this round. [3]

Permission to reproduce items where third-party owned material protected by copyright is included has been sought and cleared where possible. Every reasonable effort has been made by the publisher (UCLES) to trace copyright holders, but if any items requiring clearance have unwittingly been included, the publisher will be pleased to make amends at the earliest possible opportunity.

To avoid the issue of disclosure of answer-related information to candidates, all copyright acknowledgements are reproduced online in the Cambridge Assessment International Education Copyright Acknowledgements Booklet. This is produced for each series of examinations and is freely available to download at www.cambridgeinternational.org after the live examination series.

Cambridge Assessment International Education is part of the Cambridge Assessment Group. Cambridge Assessment is the brand name of the University of Cambridge Local Examinations Syndicate (UCLES), which itself is a department of the University of Cambridge.

© UCLES 2021